Name: .....

GreatMathWorksheets

Level 1
Unit 9.1

Counting Dots with Numbers up to 16

Complete 2 pages (page 81 & 82) within 6 minutes with > 95% accuracy.

Time Taken: ..... Total Score: .....

1.

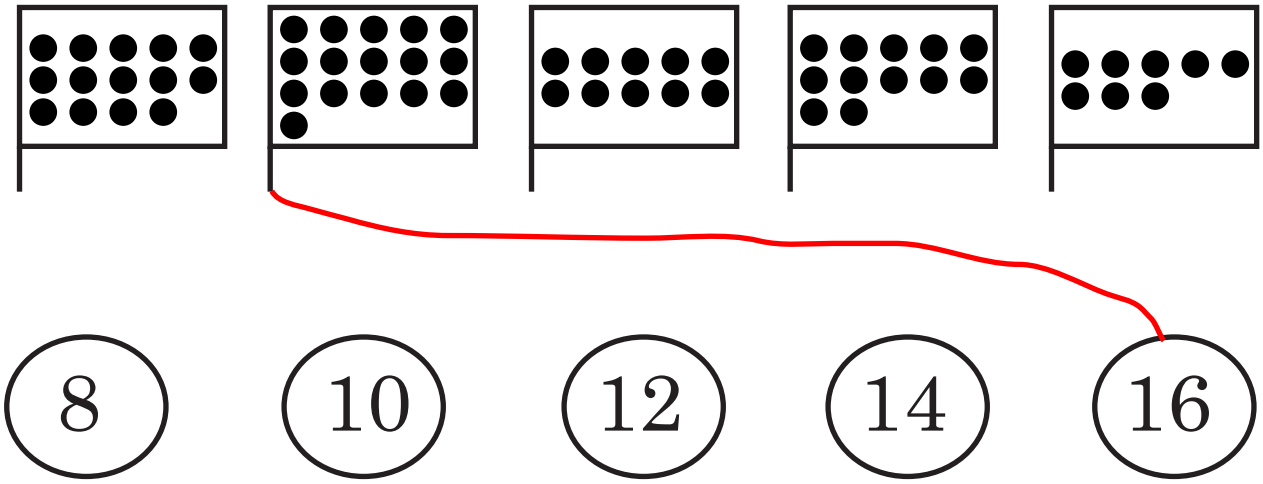

Match the following.

2. Count the dots and write the numbers.

a. 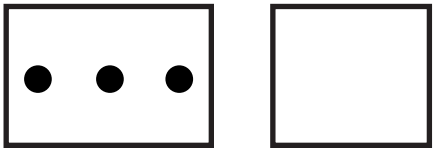

b. 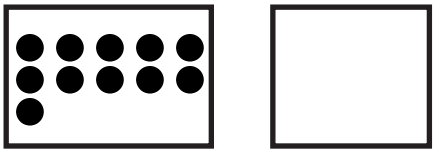

c. 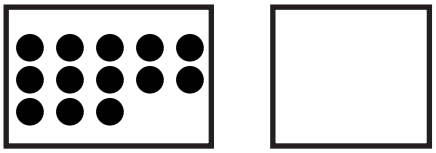

d. 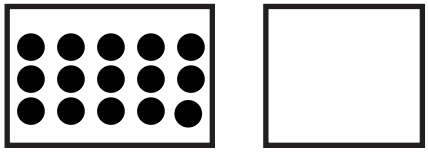

e. 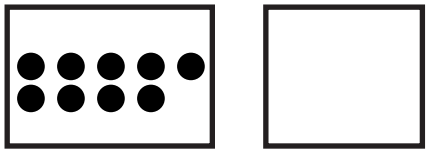

f. 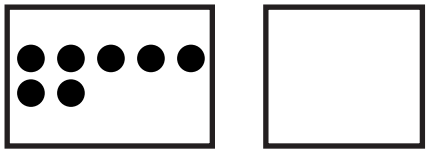

© Great Math Worksheets. Unauthorized copying or reproduction of this worksheet is strictly prohibited.

Counting Dots with Numbers up to 16

3. Write the numbers for the dots.

a. 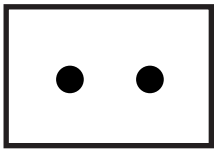

b. 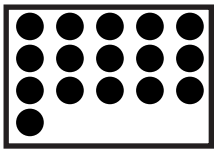

c. 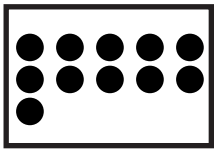

d. 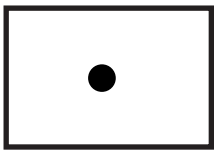

e. 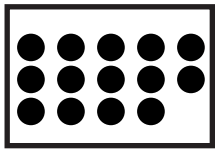

f. 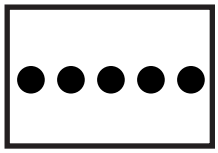

g. 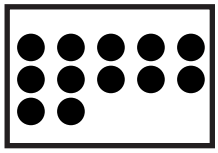

h. 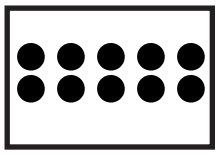

4. Solve the following problems.

Extra

i.

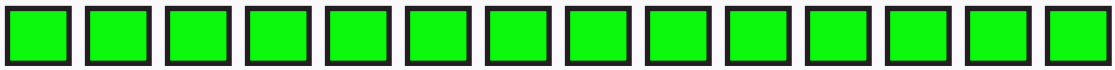

There are ☐ squares.

ii.

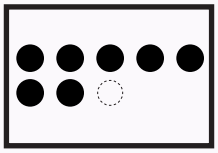

Draw one more dot and write the total number of dots.

There are ☐ dots in total.

© Great Math Worksheets. Unauthorized copying or reproduction of this worksheet is strictly prohibited.