Name: .....

GreatMathWorksheets

Level 1
Unit 10.1

Counting Dots with Numbers up to 12

Complete 2 pages (page 91 & 92) within 6 minutes with > 95% accuracy.

Time Taken: ..... Total Score: .....

1.

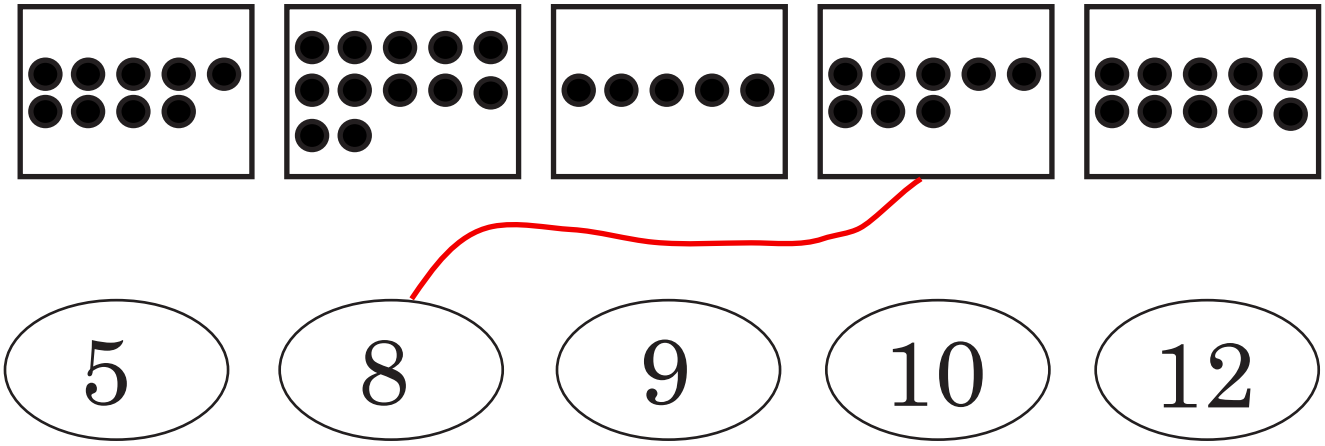

Match the following.

2. Count the dots and write the numbers.

a. 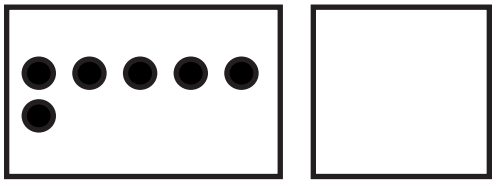

b. 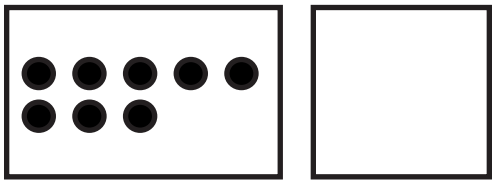

c. 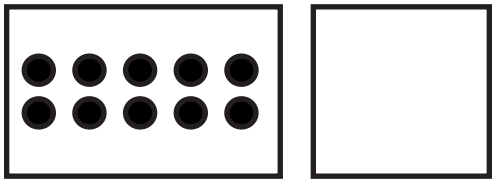

d. 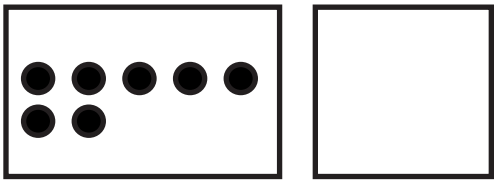

e. 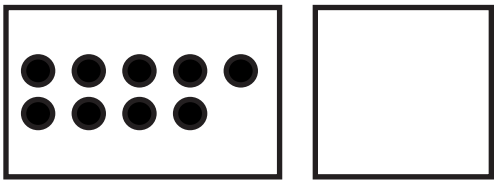

f. 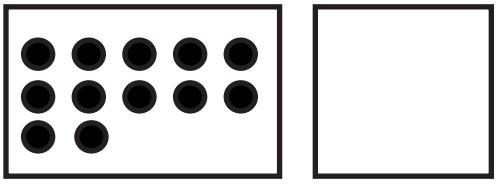

© Great Math Worksheets. Unauthorized copying or reproduction of this worksheet is strictly prohibited.

Counting Dots with Numbers up to 12

3. Write the numbers for the dots.

a. 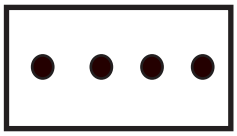

b. 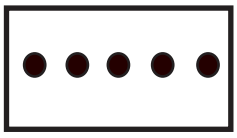

c. 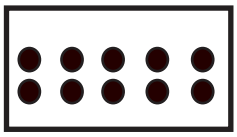

d. 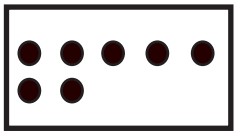

e. 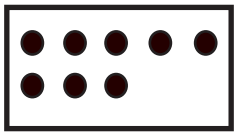

f. 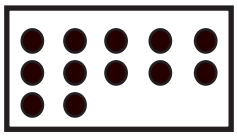

g. 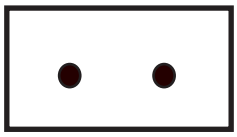

h. 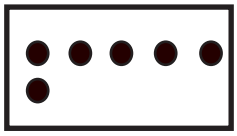

4. Solve the following problems.

Extra

i. A farmer has 5 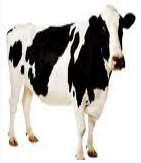 .

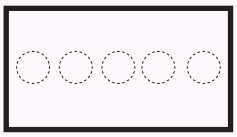

Draw dots to show the number of cows.

ii.

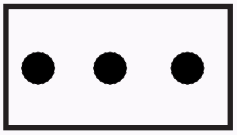

The dots show the number of tigers in a zoo.

So, there are ☐ tigers in the zoo.

© Great Math Worksheets. Unauthorized copying or reproduction of this worksheet is strictly prohibited.