Great MathWorksheets

Grade 2 – Lesson 24

Math Practice Sheets

Understanding Patterns and Numbers to 1,000 Part II

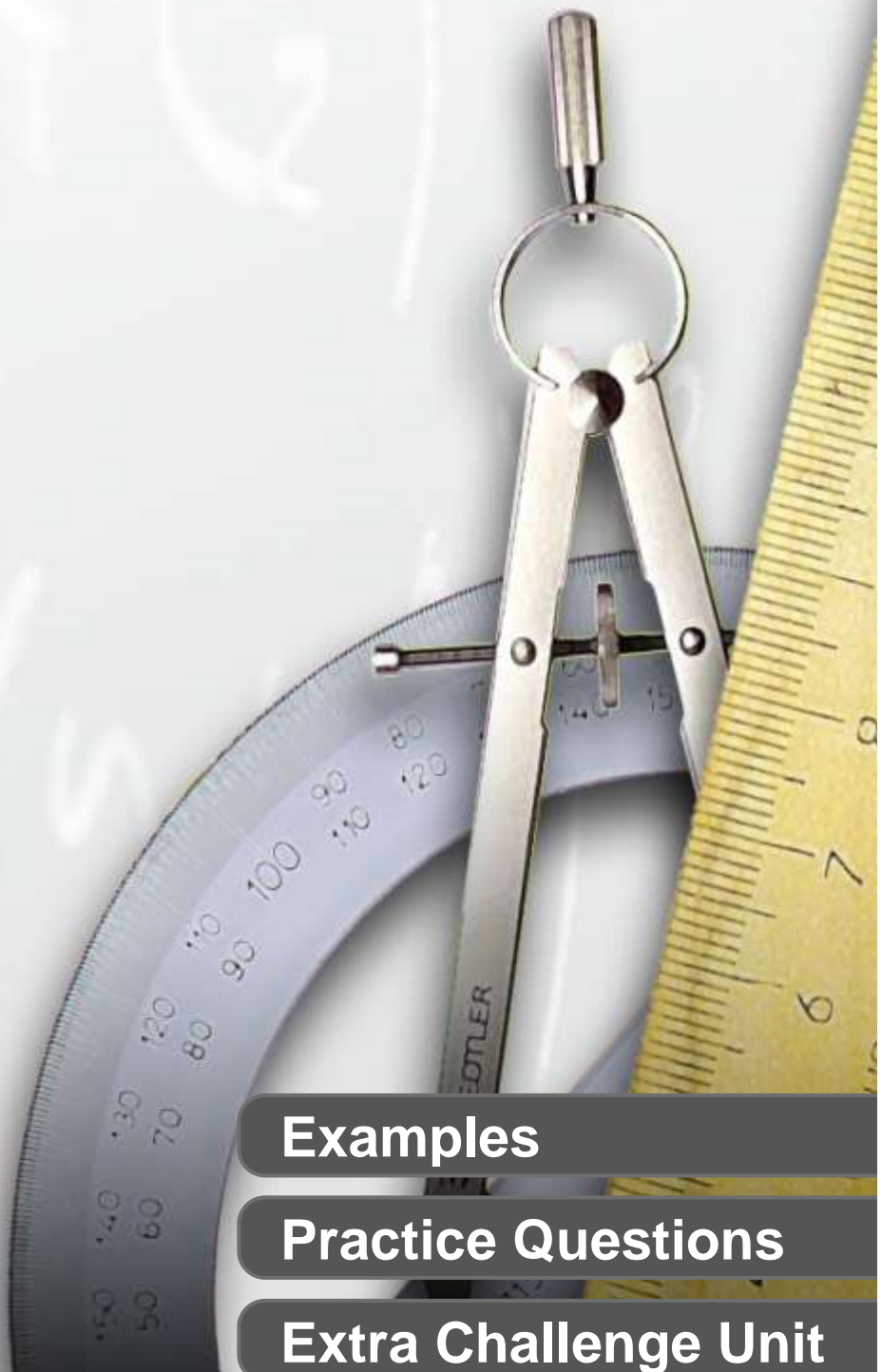

Examples

Practice Questions

Extra Challenge Unit

Student Name

_____

Unit 24.1 Numbers: Before, After, and in Between

Example

Look at the following numbers.

258 259 260

Which number comes just before 259? 258

What is the number in between 258 and 260? 259

Which number comes just after 259? 260

Exercise

1. Write the number that is one after.

a) 249 →

b) 126 →

c) 875 →

d) 782 →

e) 501 →

f) 333 →

g) 918 →

h) 294 →

i) 653 →

j) 400 →

© Great Math Worksheets. Unauthorized copying or reproduction of this worksheet is strictly prohibited.