Great MathWorksheets

Grade 2 – Review 5

# Math Practice Sheets

## Review of Lesson 17, 18, 19, and 20

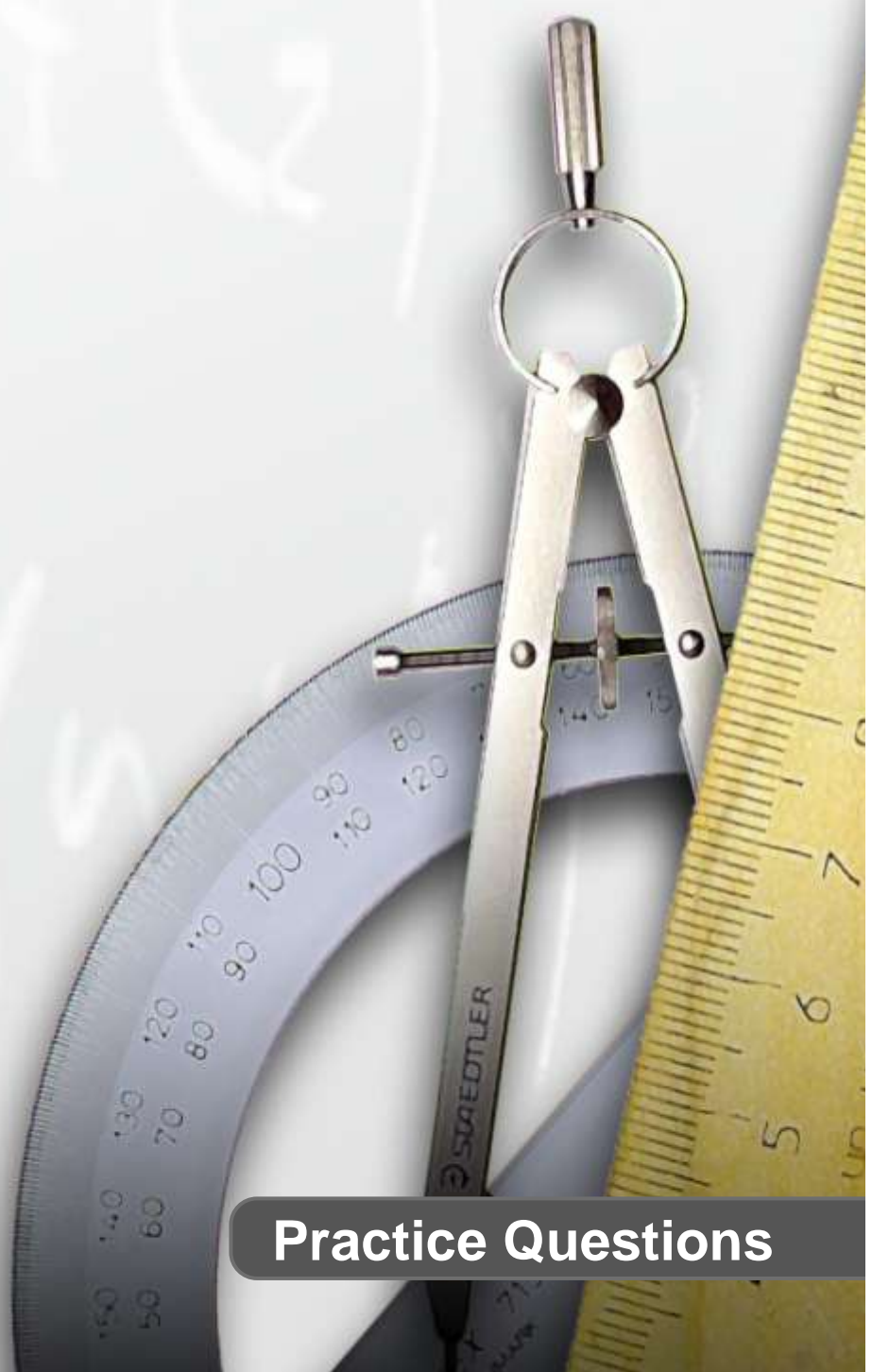


Practice Questions

Student Name

_____

# Unit R5.1 Understanding Fractions

**Exercise**

1. Divide the following shapes into equal parts by drawing line(s) of symmetry.

a)

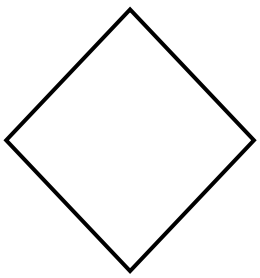

Fourths

b)

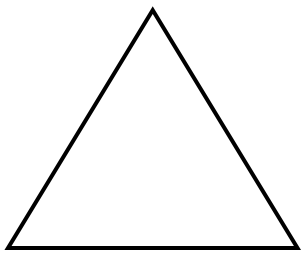

Thirds

c)

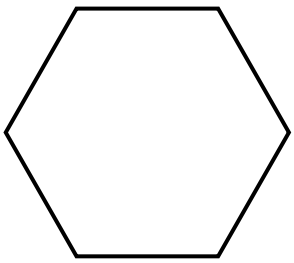

Sixths

d)

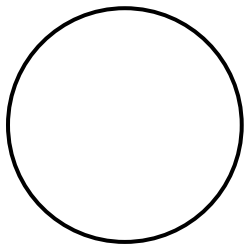

Halves

2. What is the fraction of the shaded parts of each of the figures below?

a)

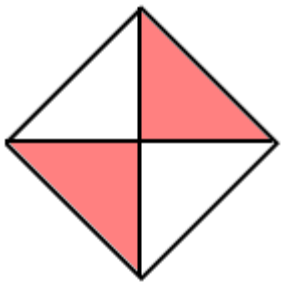

b)

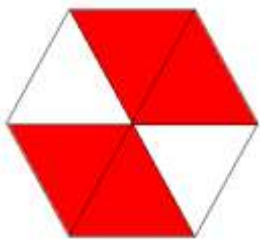

c)

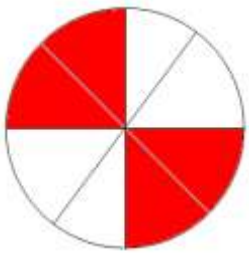

d)

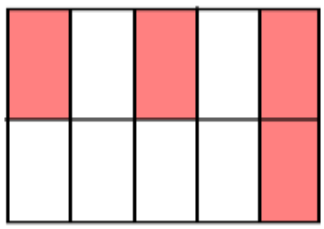

© Great Math Worksheets. Unauthorized copying or reproduction of this worksheet is strictly prohibited.